NAME _____ DATE _____

WRITING NUMBERS IN DIFFERENT FORMS

Draw the following numbers and also write in expanded unit numeral and word forms.

1) Draw 282 using only tens and ones.

Expanded form = _____ + __

Unit numeral = _____

Word form = ___ tens + __ ones

2) Draw 261 using only tens and ones.

Expanded form = _____ + __

Unit numeral = _____

Word form = ___ tens + __ one.

3) Draw 750 using only tens and ones.

Expanded form = _____ + ___

Unit numeral = _____

Word form = __ hundreds + ___ ones.

edubuzzkids.com © 2015. All Rights Reserved.